FORM 1 ENDTERM 3 EXAM

MATHEMATICS

NAME …….ADM……CLASS……

INSTRUCTIONS TO CANDIDATES

1.Write your name and index number in the spaces provided at the top of this page.
2.This paper consists of two sections: ***Section l and Section II***
3.Answer all questions in ***section l****and 3 questions in* ***Section II.***
4. Show all the steps in your calculations in the spaces provided, giving your answers at each stage in the spaces below each question.
5.Marks may be given for correct working even if the answer is wrong.
6.Non- programmable silent electronic calculators ***and KNEC*** *Mathematical tables may be used.*

SECTION A: 40MKS

1) Evaluate $\frac{-4 \text{ of } (-4 + -15 \div 5) + -3 - 4 \div 2)}{84 \div -7 + 3 - -5}$ (3mks)

2) Express the following numbers in terms of their prime factors.(2mks)

196

3)Three tanks are capable of holding 36, 84 and 90 litres of milk. Determine the capacity of the greatest vessel which can be used to fill each one of them an exact number of times. (2 mk)

4) The cost of 5 skirts and 3 blouses is sh. 1750. Mueni bought three of the skirts and one of the blouses for sh.850. Find the cost of each item. (3 mks)

2) Forty five men can construct a road 210m long in 60 days. What length would be constructed by 72 men in 50 day assuming that all work at the same rate? (3mks)

3) Using tables to find the Square root of 0.146 (2mks)

4)

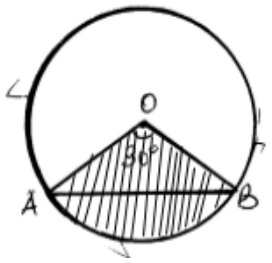

The figure below shows a circle centre O. ChordAB subtends 30^0 at the centre. If the area of the shaded section is $5.25cm^2$, find the radius of the circle $\left(Take\ \pi = \frac{22}{7}\right)$ (3mks)

5) Juma, Ali and Hassan share the profit of their business in the ratios 3:7: 9 respectively. If Juma receives Ksh 60000. How much profit did the business yield? (2mks)

6) The exterior angle of a regular polygon is an eighth of the interior angle. How many sides does the regular polygon have? (3 marks)

7) Express each of the following as a fraction; (2 mks)

$3.\dot{7}\dot{2}$

8) Find the ratio of x: z if x: y=9:10 and y:z=5:3. (3mks)

9)

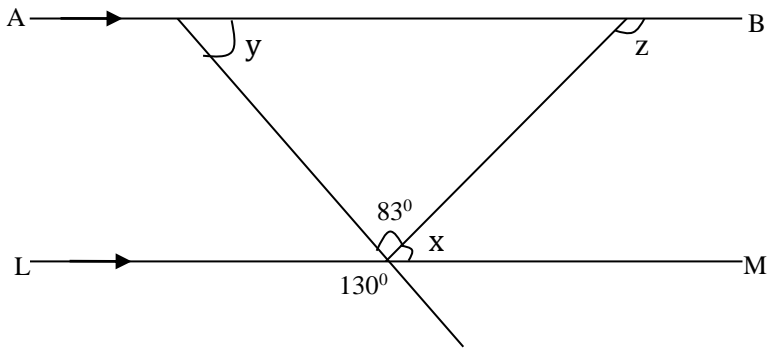

In the figure below, lines AB and LM are parallel.

(a) Find the values of the angles marked x, and z. (2 mks)

10) Solve for y in the following equation;(3mks)

$$\frac{y+3}{3}+\frac{y-3}{4}=\frac{1}{12}$$

11) A Kenyan company received US Dollars 100,000.The money was converted into Kenya shillings in a bank which buys and sells foreign currencies as follows:

	Buying (in Kenya shillings)	**Selling** (in Kenya shillings)
1 US Dollar	77.24	77.44
1 Sterling Pound	121.93	122.27

Calculate the amount of money, in Kenya shillings, the company received. (3mks)

12)

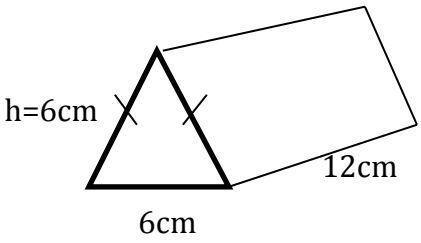

The diagram below show a triangular prism.

Find the surface area of the prism. 5mks

SECTION II*(Answer ALLquestions in this section)*

13) The table below shows a time table for a public surface vehicle operating between two towns A and D via town B and C.

town	Arrival time	Departure time
A		8:20am
B	10:40pm	11:00am
C	2:30 pm	2:50pm
D	4:pm	

(i) At what time in 24hour clock system:

a) The vehicle leaves town A. 2mks

b) The vehicle arrives in town D. 2mks

c) How long does it take to travel from town A to D. 4mks

d) If the distance between the two towns A and D is 900km, find the average speed of the vehicle. 2mks

14) (a) The table below shows measurements, in metres, made by a surveyor in his field book. Using a scale of 1cm to represent 20m construct a diagram to represent this information. (5mks)

	G	
F50	280	
	250	
	200	E40
	150	D100
C120	100	
	40	B50
	A	

(b) Calculate the area of the above piece of land in hectares. (5mks)

17) Use a ruler and a pair of compasses only in this question.

(a) Construct triangle ABC in which AB = 7 cm, BC = 8 cm and $\angle ABC = 60^0$. (4mks)

(b) Measure (i) side AC. (1mk)

(ii) ∠ ACB. (1mk)

(c) On the same diagram, drop a perpendicular from C to meet AB at D. Measure CD hence calculate the area of the triangle (4mks)